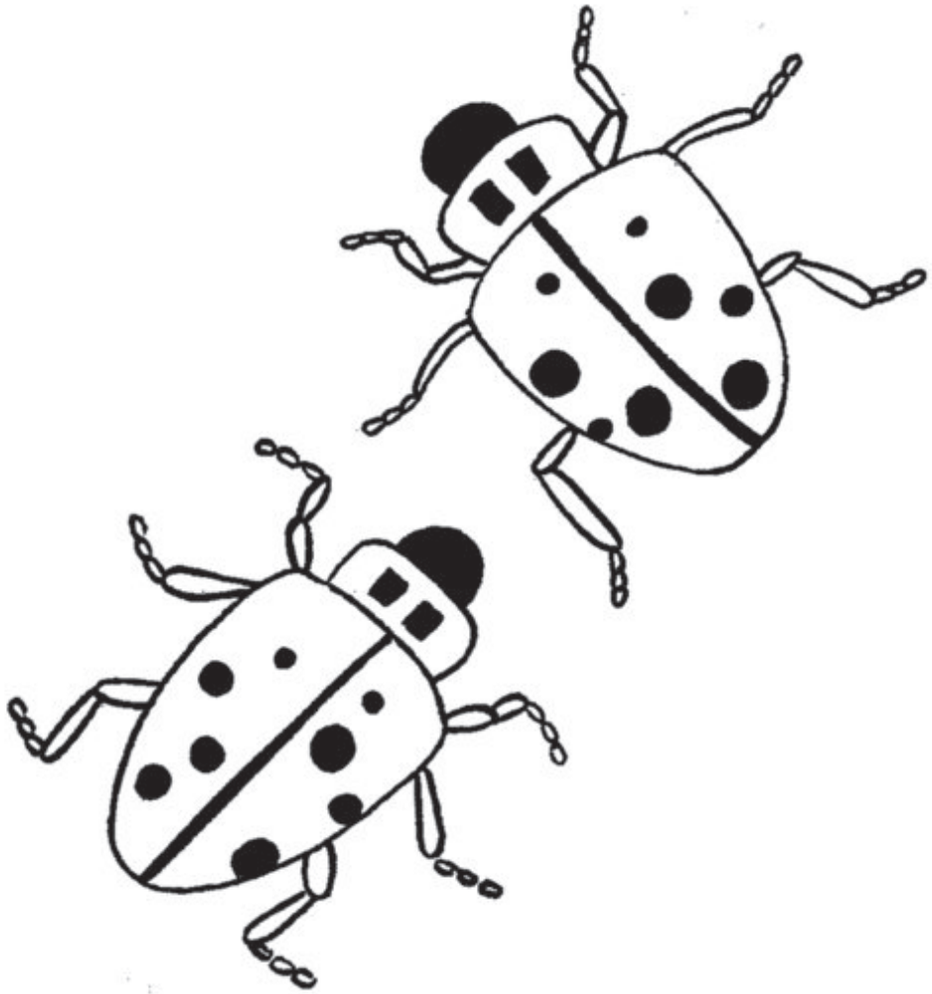

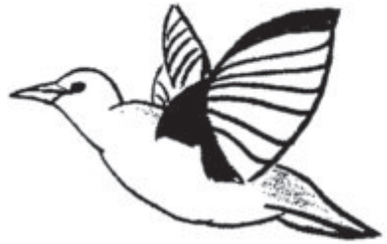

Combien de pattes ont
deux coccinelles ?

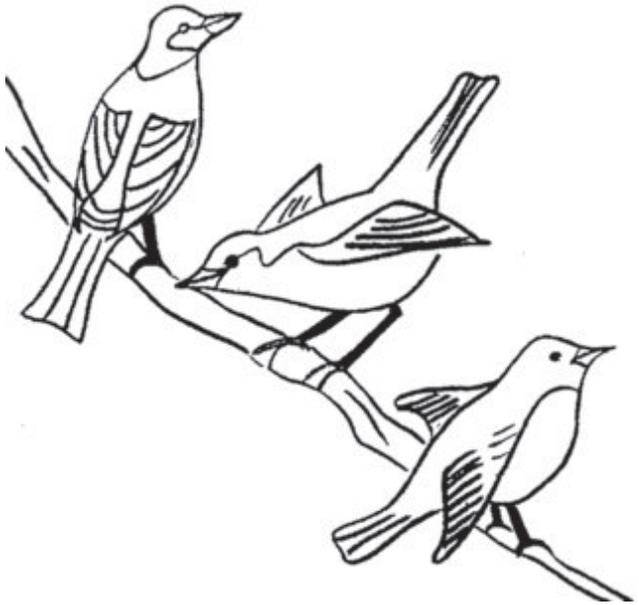

Combien d'ailes ont quatre oiseaux ?

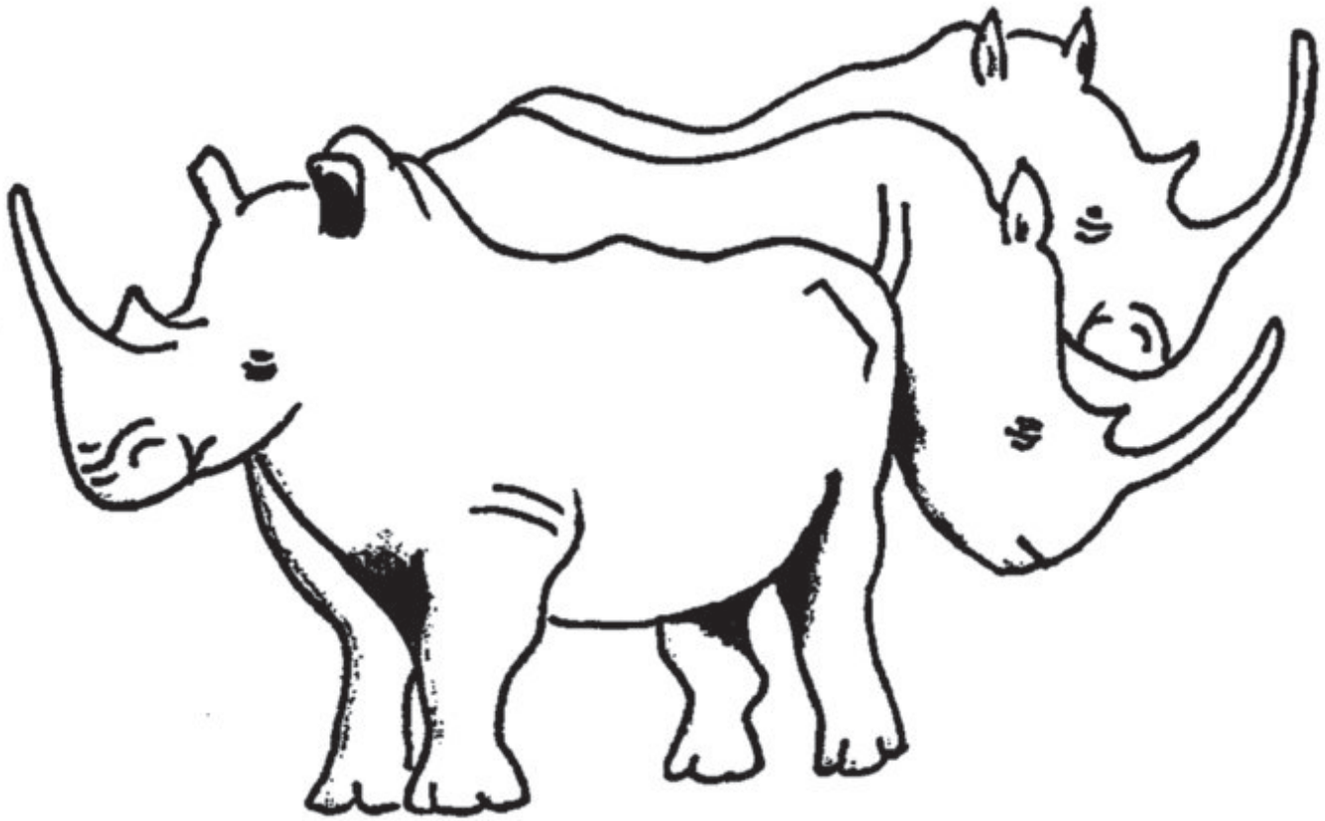

Combien de cornes ont
trois rhinocéros ?

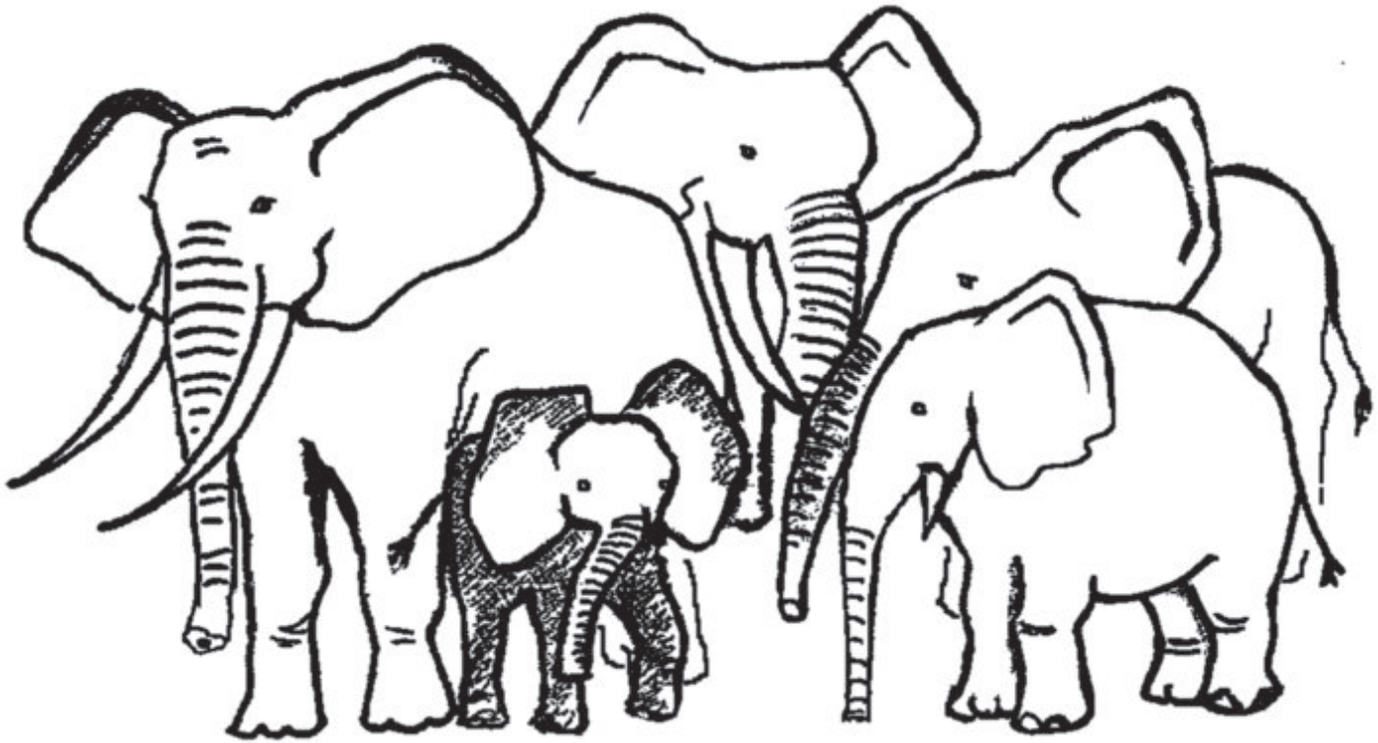

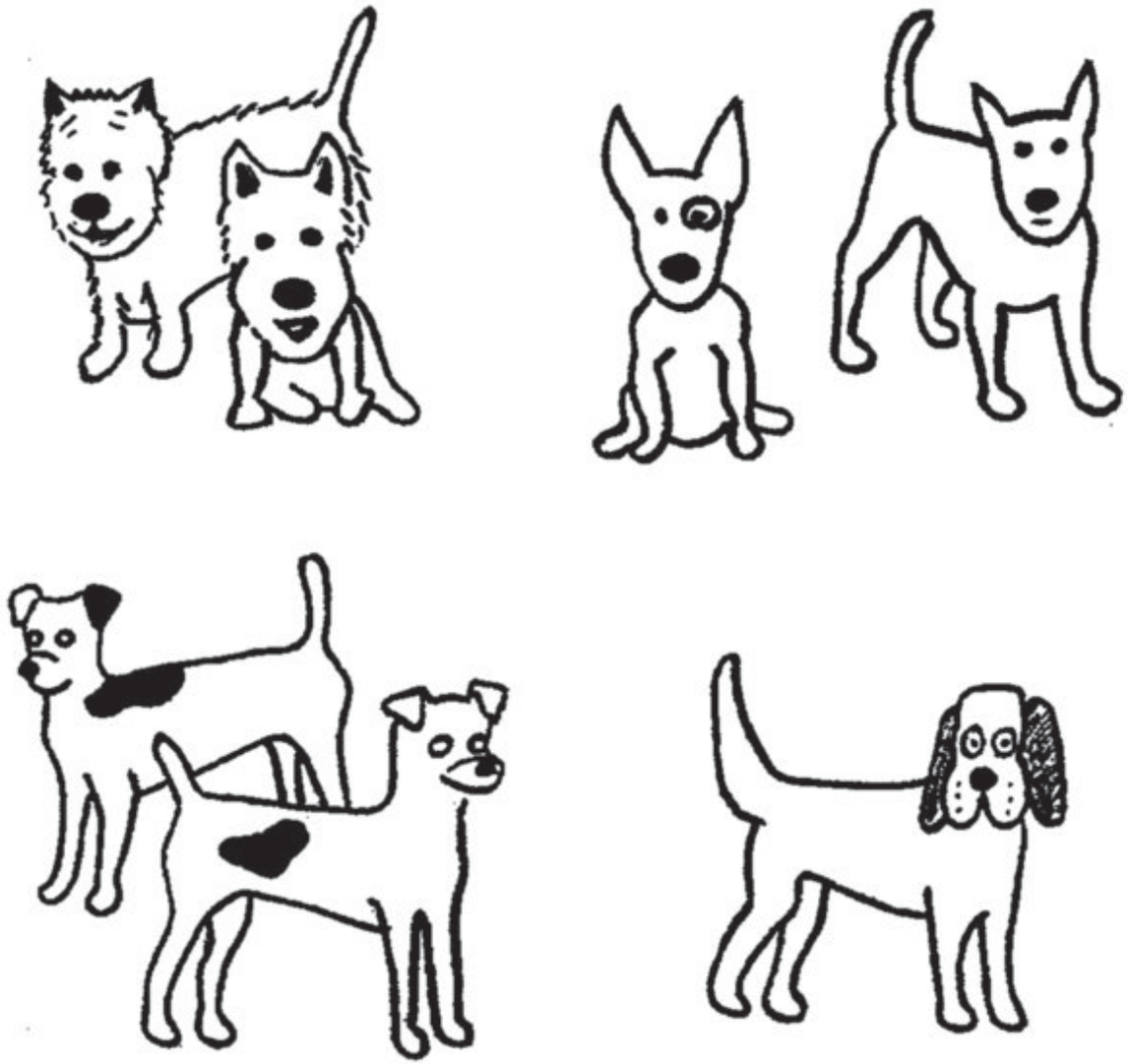

Combien de trompes
ont cinq éléphants ?

Combien d'oreilles ont sept chiens ?

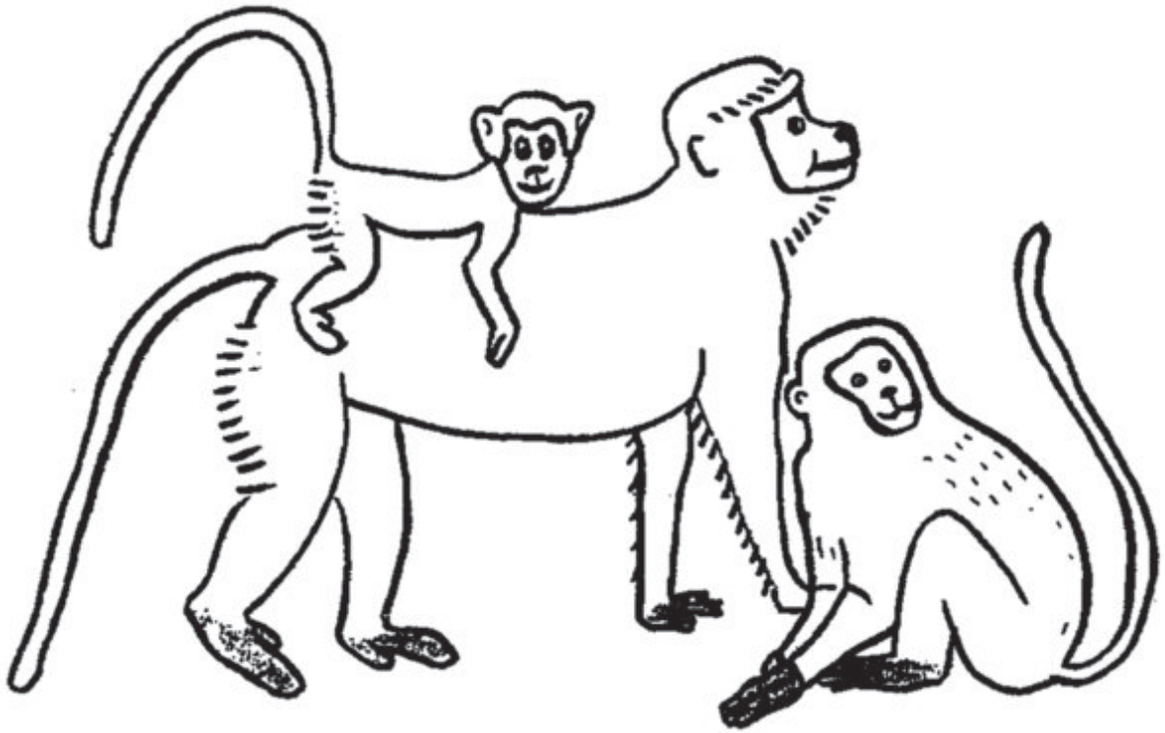

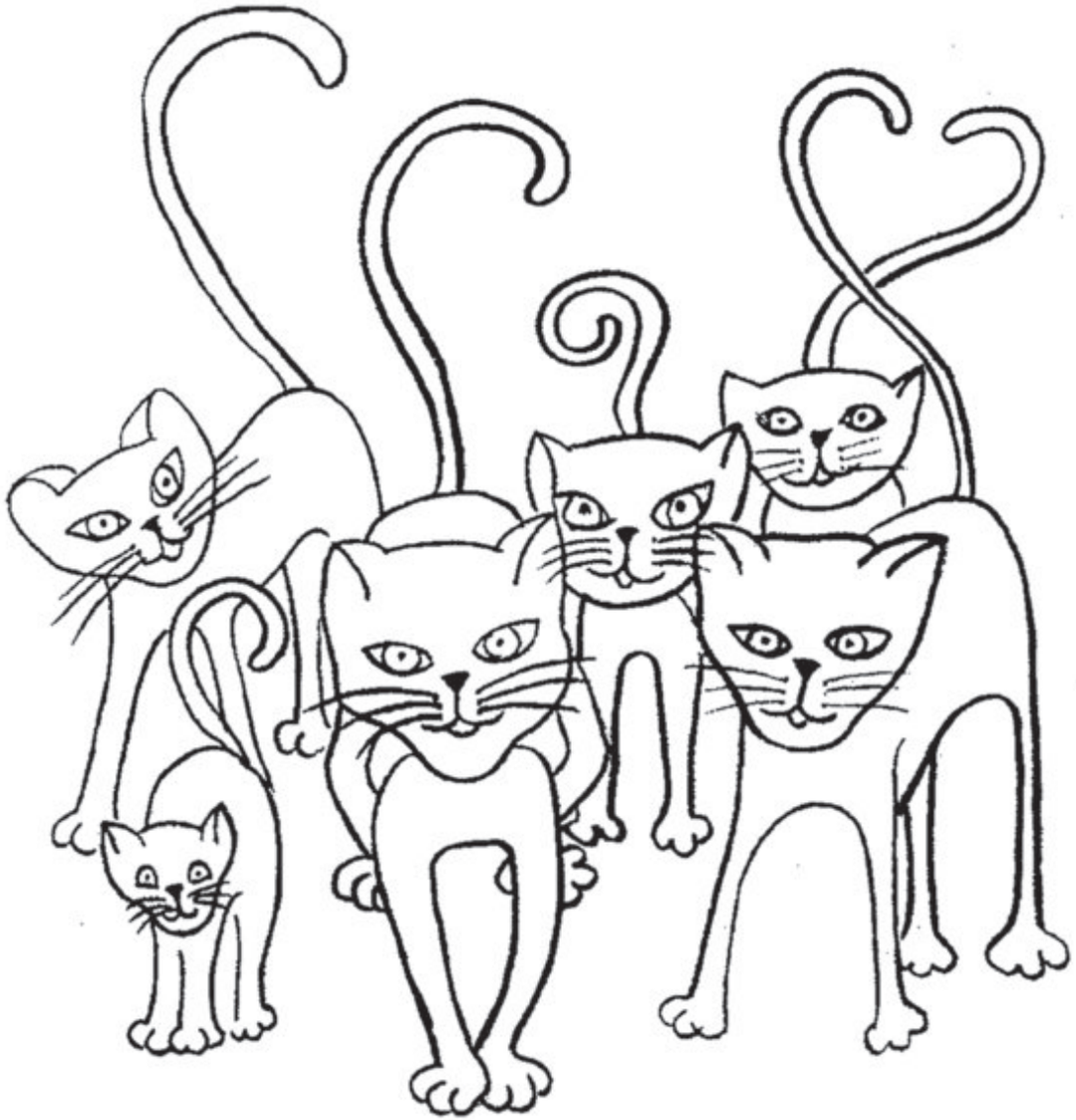

Combien de queues
ont trois singes ?

Combien d'yeux ont six chats ?

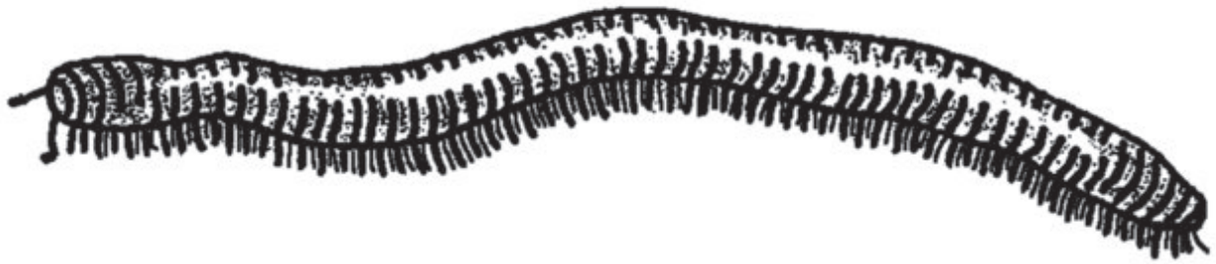

Combien de pattes a un ver ?